Draw and name equation of diagonal lines on a graph

Name:	Class:	Date:

Mark	/ 8	%

1)

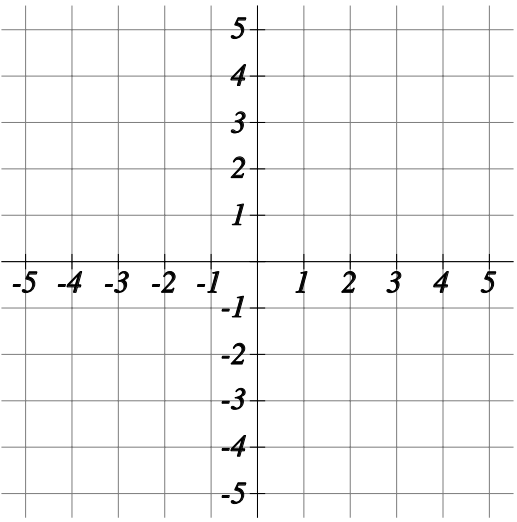

Draw the line $y = -x$ on the grid below

[1]

2)

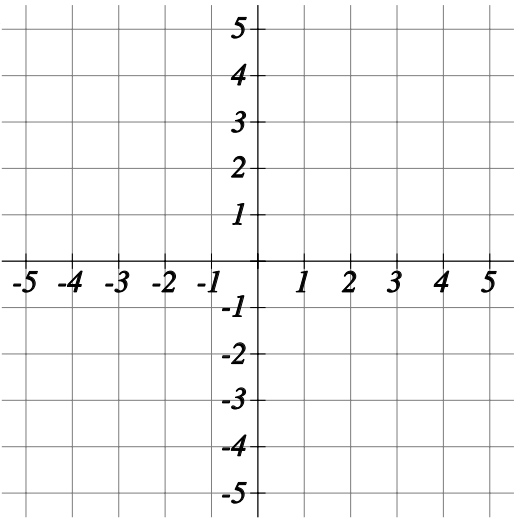

Draw the line $y = -2x$ on the grid below

[1]

Copyright Mathster.com 2014. Licensed by Your School with permission to redistribute

3)

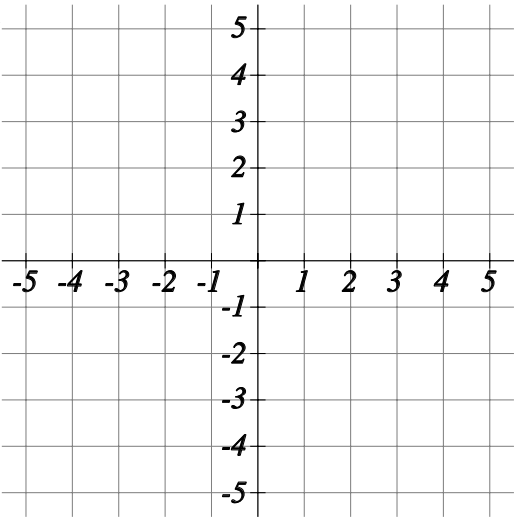

Draw the line $y = x + 1$ on the grid below

[1]

4)

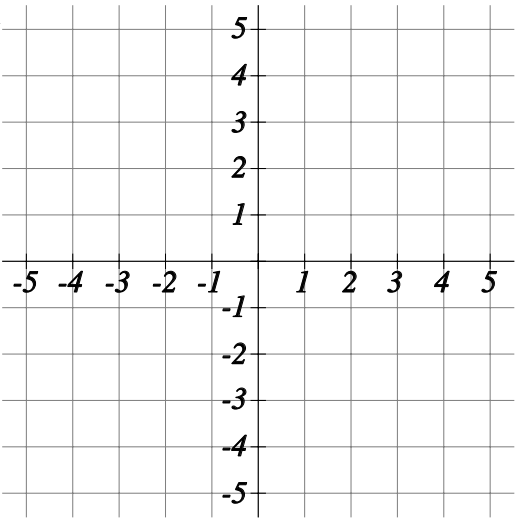

Draw the line $y = 3x + 3$ on the grid below

[1]

5)

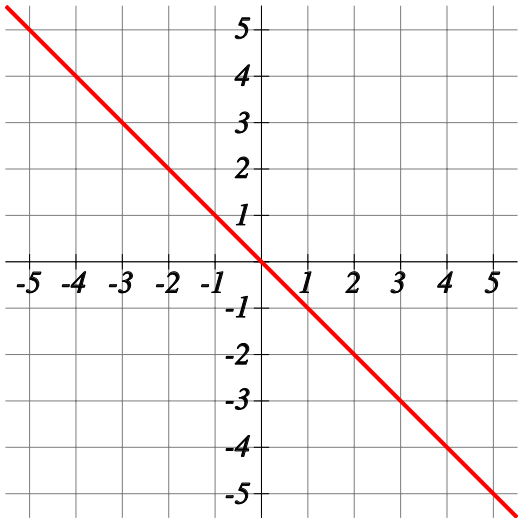

Find the equation of the following line. [1]

y = ☐

Copyright Mathster.com 2014. Licensed by Your School with permission to redistribute

6)

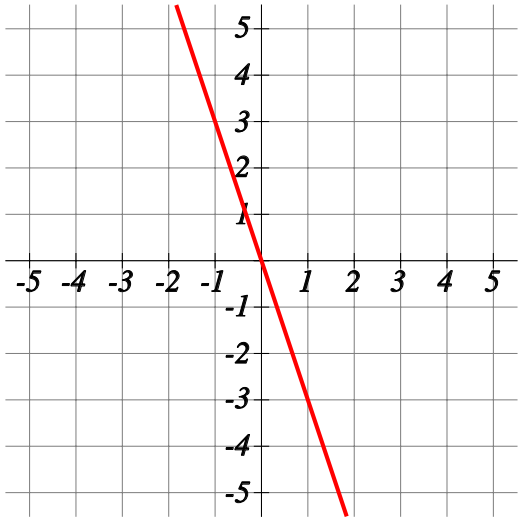

Find the equation of the following line. [1]

y = ☐

7)

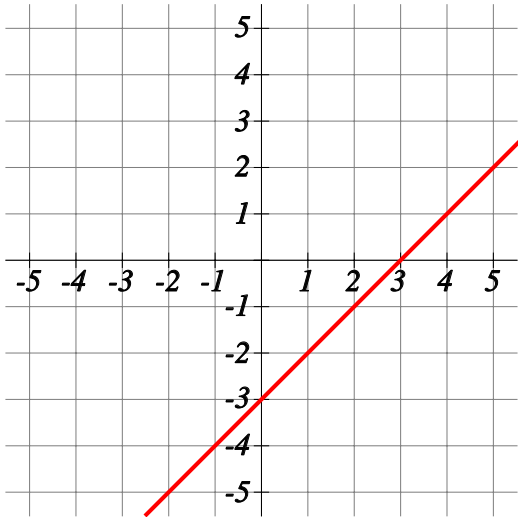

Find the equation of the following line. [1]

y = ☐

8)

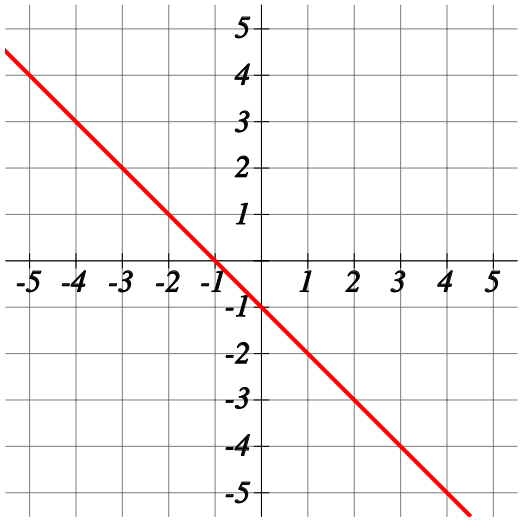

Find the equation of the following line. [1]

y = ☐

Copyright Mathster.com 2014. Licensed by Your School with permission to redistribute

Solutions for the assessment Draw and name equation of diagonal lines on a graph

1)

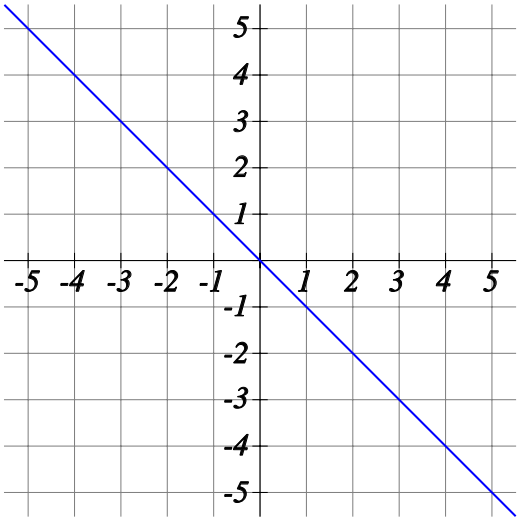

2)

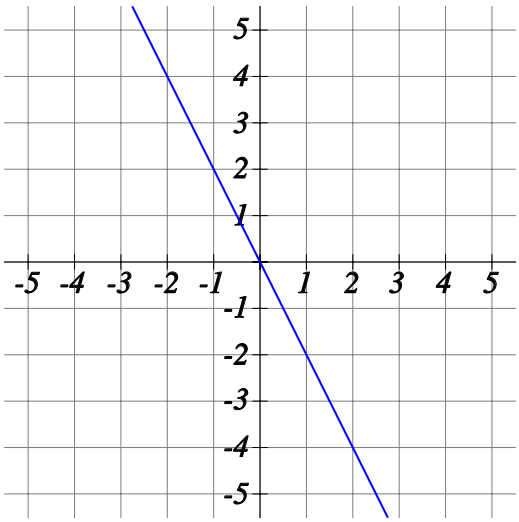

3)

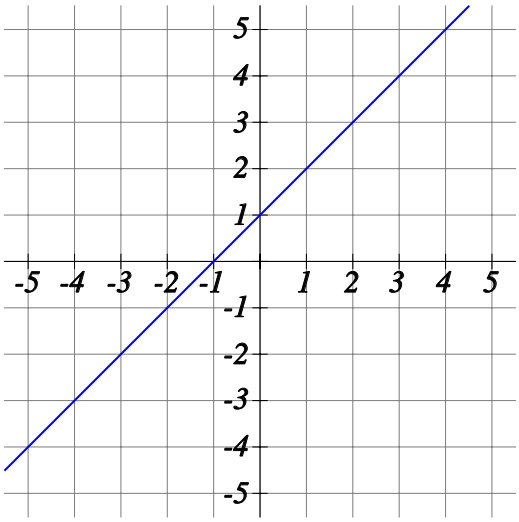

Copyright Mathster.com 2014. Licensed by Your School with permission to redistribute

4) 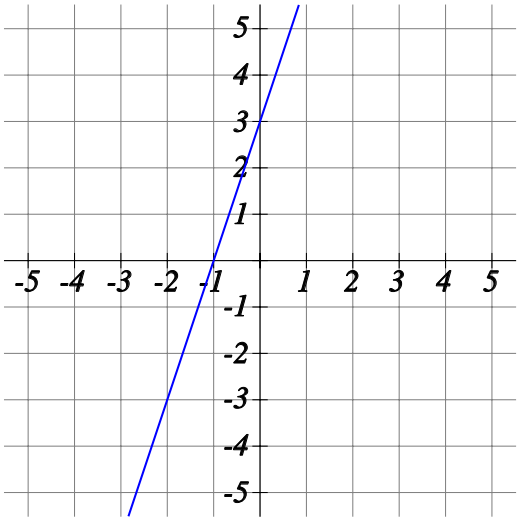

5) $y = -x$

6) $y = -3x$

7) $y = x - 3$

8) $y = -x - 1$

Copyright Mathster.com 2014. Licensed by Your School with permission to redistribute